Please check the examination details below before entering your candidate information

Candidate surname	Other names

Centre Number | Candidate Number

Pearson Edexcel Level 1/Level 2 GCSE (9–1)

Friday 10 November 2023

Morning (Time: 1 hour 30 minutes)

Paper reference **1MA1/2H**

Mathematics

PAPER 2 (Calculator)

Higher Tier

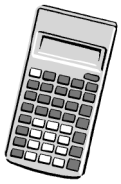

You must have: Ruler graduated in centimetres and millimetres, protractor, pair of compasses, pen, HB pencil, eraser, calculator, Formulae Sheet (enclosed). Tracing paper may be used.

Total Marks

Instructions

- Use **black** ink or ball-point pen.
- **Fill in the boxes** at the top of this page with your name, centre number and candidate number.
- Answer **all** questions.
- Answer the questions in the spaces provided – *there may be more space than you need.*
- You must **show all your working**.
- Diagrams are **NOT** accurately drawn, unless otherwise indicated.
- **Calculators may be used.**
- If your calculator does not have a π button, take the value of π to be 3.142 unless the question instructs otherwise.

Information

- The total mark for this paper is 80
- The marks for **each** question are shown in brackets – *use this as a guide as to how much time to spend on each question.*

Advice

- Read each question carefully before you start to answer it.
- Try to answer every question.
- Check your answers if you have time at the end.

Turn over ▶

©2023 Pearson Education Ltd.
Z:1/1/1/1/

P 6 9 5 3 4 A 0 1 2 0

Pearson

Answer ALL questions.

Write your answers in the spaces provided.

You must write down all the stages in your working.

1 (a) Expand and simplify $3(2y - 5) + 7(y + 2)$

.....

(2)

(b) Factorise fully $6x^2 + 15x$

.....

(2)

(c) Make g the subject of the formula $f = 3g + 11$

.....

(2)

(Total for Question 1 is 6 marks)

DO NOT WRITE IN THIS AREA
DO NOT WRITE IN THIS AREA
DO NOT WRITE IN THIS AREA

2 Karen is organising a party for a charity.

She spends
£100 on food
£120 on a hall
£80 on a DJ.

Karen sells 54 tickets for the party.
Each ticket costs £7.50

Work out the percentage profit Karen makes for the charity.

.....%

(Total for Question 2 is 4 marks)

DO NOT WRITE IN THIS AREA
DO NOT WRITE IN THIS AREA
DO NOT WRITE IN THIS AREA

3 Andrew invests £4500 in a savings account for 2 years.
The account pays compound interest at a rate of 3.4% per year.

Calculate how much Andrew has in this savings account at the end of the 2 years.

£.....

(Total for Question 3 is 2 marks)

4 Solve $5x - 14 = 52 - x$

$x =$ .....

(Total for Question 4 is 3 marks)

DO NOT WRITE IN THIS AREA
DO NOT WRITE IN THIS AREA
DO NOT WRITE IN THIS AREA

DO NOT WRITE IN THIS AREA
DO NOT WRITE IN THIS AREA
DO NOT WRITE IN THIS AREA

5 Chris, Debbie and Errol share some money in the ratio 3 : 4 : 2
Debbie gets £120

Chris then gives some of his share to Debbie and some of his share to Errol.
The money that Chris, Debbie and Errol each have is now in the ratio 2 : 5 : 3

How much money did Chris give to Errol?

£.....

(Total for Question 5 is 4 marks)

6 The bearing of port *B* from port *A* is 147°

Work out the bearing of port *A* from port *B*.

.....°

(Total for Question 6 is 2 marks)

7

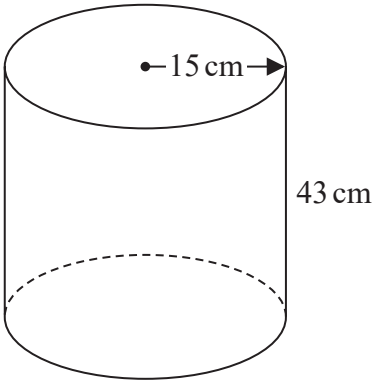

The diagram shows an empty tank in the shape of a cylinder.

The cylinder has radius 15 cm and height 43 cm.

Water flows into the tank at a rate of 0.47 litres per minute.

Calculate the number of minutes it will take to completely fill the tank.
Give your answer correct to the nearest minute.

..... minutes

(Total for Question 7 is 4 marks)

DO NOT WRITE IN THIS AREA
DO NOT WRITE IN THIS AREA
DO NOT WRITE IN THIS AREA

8 A number x is written correct to 2 significant figures.

The result is 1.9

Complete the error interval for x.

..... $\leqslant x <$ .....

(Total for Question 8 is 2 marks)

9 Expand and simplify $(x + 7)(x - 2)(x + 3)$

.....

(Total for Question 9 is 3 marks)

DO NOT WRITE IN THIS AREA
DO NOT WRITE IN THIS AREA
DO NOT WRITE IN THIS AREA

10 Shakir has to complete two tests.
He can either pass or fail each test.

The probability that he will pass the first test is 0.87

If he passes the first test the probability he will pass the second test is 0.94
If he fails the first test the probability he will pass the second test is 0.73

(a)

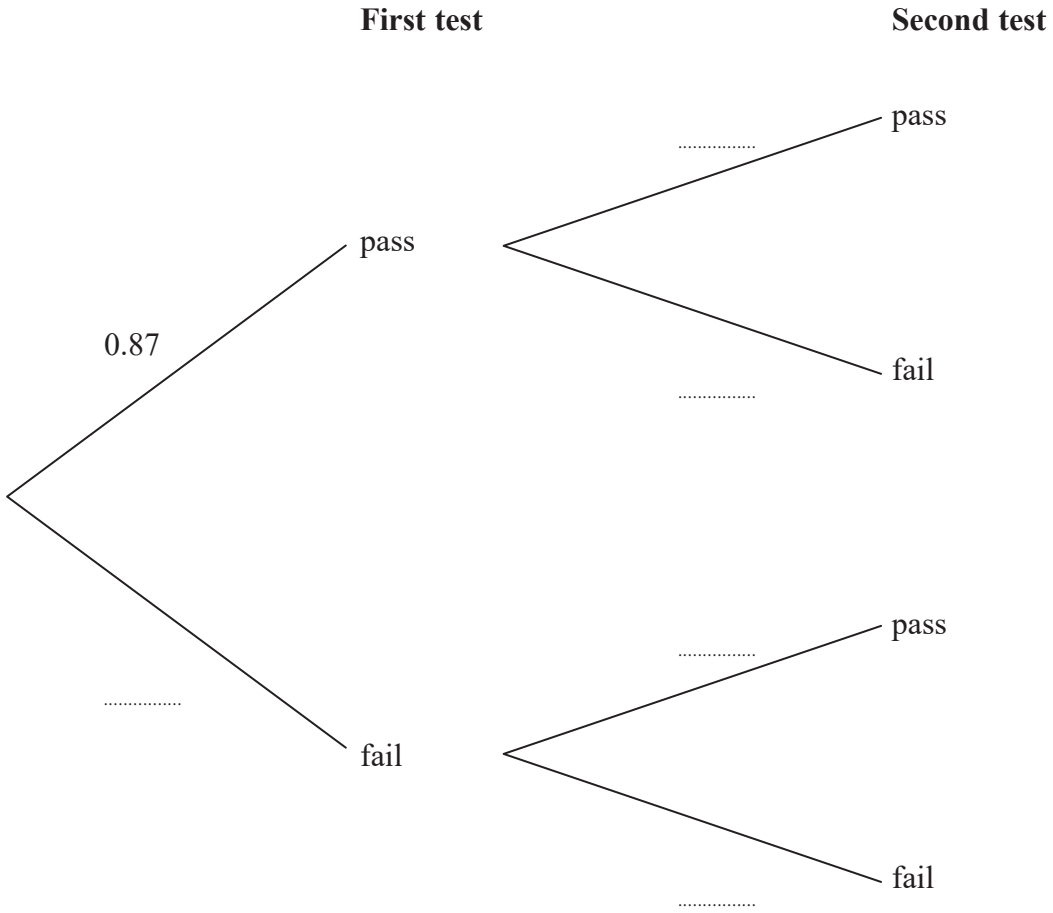

Complete the probability tree diagram for this information.

(2)

(b) Work out the probability that Shakir passes at least one of the tests.

.....

(3)

(Total for Question 10 is 5 marks)

DO NOT WRITE IN THIS AREA
DO NOT WRITE IN THIS AREA
DO NOT WRITE IN THIS AREA

11

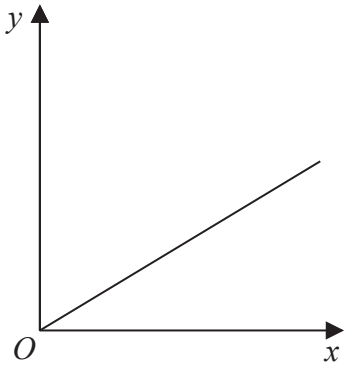

Graph **A**

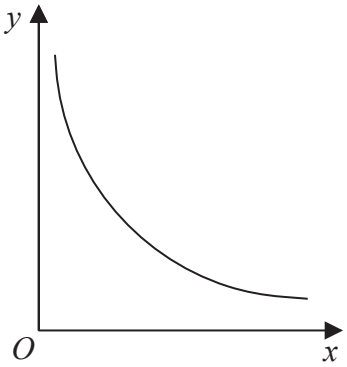

Graph **B**

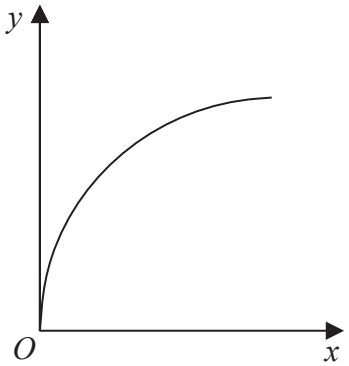

Graph **C**

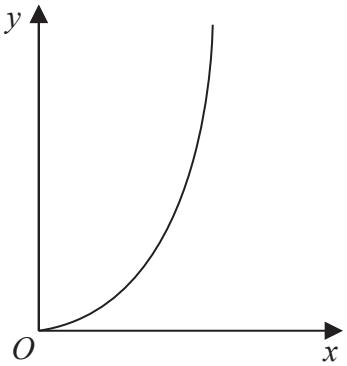

Graph **D**

The graphs of y against x represent four different types of proportionality.

Match each type of proportionality in the table to the correct graph.

Type of proportionality	**Graph**
$y \propto x^2$	
$y \propto x$	
$y \propto \frac{1}{x}$	
$y \propto \sqrt{x}$	

(Total for Question 11 is 2 marks)

DO NOT WRITE IN THIS AREA
DO NOT WRITE IN THIS AREA
DO NOT WRITE IN THIS AREA

12 A is the point with coordinates (7, 13)
B is the point with coordinates (−3, 21)
C is the point with coordinates (15, 23)

M is the midpoint of AB.
N is the midpoint of BC.

Work out the distance between M and N.
Give your answer correct to 1 decimal place.

.....

(Total for Question 12 is 3 marks)

DO NOT WRITE IN THIS AREA
DO NOT WRITE IN THIS AREA
DO NOT WRITE IN THIS AREA

13 Prove algebraically that $0.0\dot{7}2\dot{3}$ can be written as $\frac{241}{3330}$

(Total for Question 13 is 3 marks)

14 y is proportional to x^2
$y = 3$ when $x = 0.5$

x is inversely proportional to w
$x = 2$ when $w = 0.2$

Find the value of y when $w = 2$

$y =$ .....

(Total for Question 14 is 5 marks)

DO NOT WRITE IN THIS AREA
DO NOT WRITE IN THIS AREA
DO NOT WRITE IN THIS AREA

15

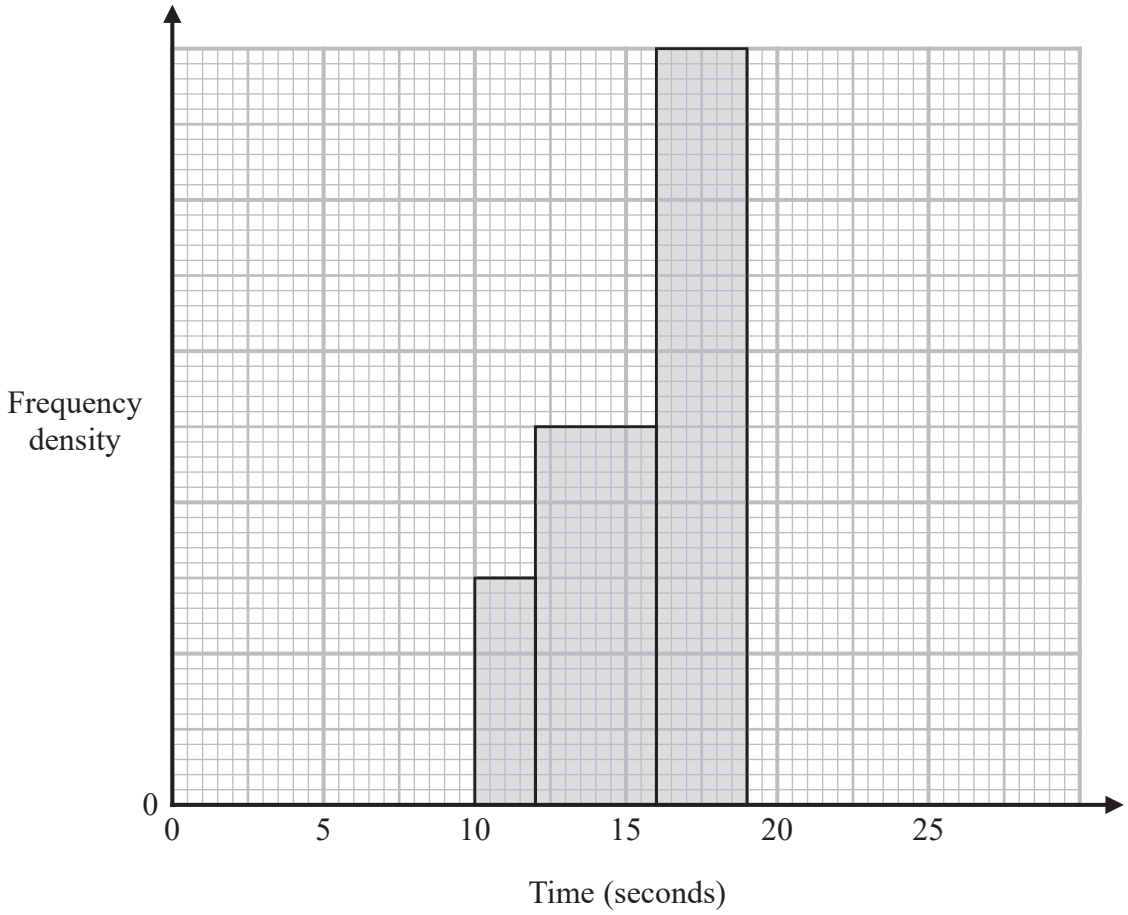

The incomplete table and the incomplete histogram give information about the times taken by some students to run a race.

Time (t seconds)	**Frequency**
$10 < t \leqslant 12$	
$12 < t \leqslant 16$	10
$16 < t \leqslant 19$	15
$19 < t \leqslant 21$	9
$21 < t \leqslant 26$	7

None of these students had a time for the race such that $t \leqslant 10$ or $t > 26$

(a) Use the histogram to complete the table.

(1)

(b) Use the table to complete the histogram.

(2)

DO NOT WRITE IN THIS AREA
DO NOT WRITE IN THIS AREA
DO NOT WRITE IN THIS AREA

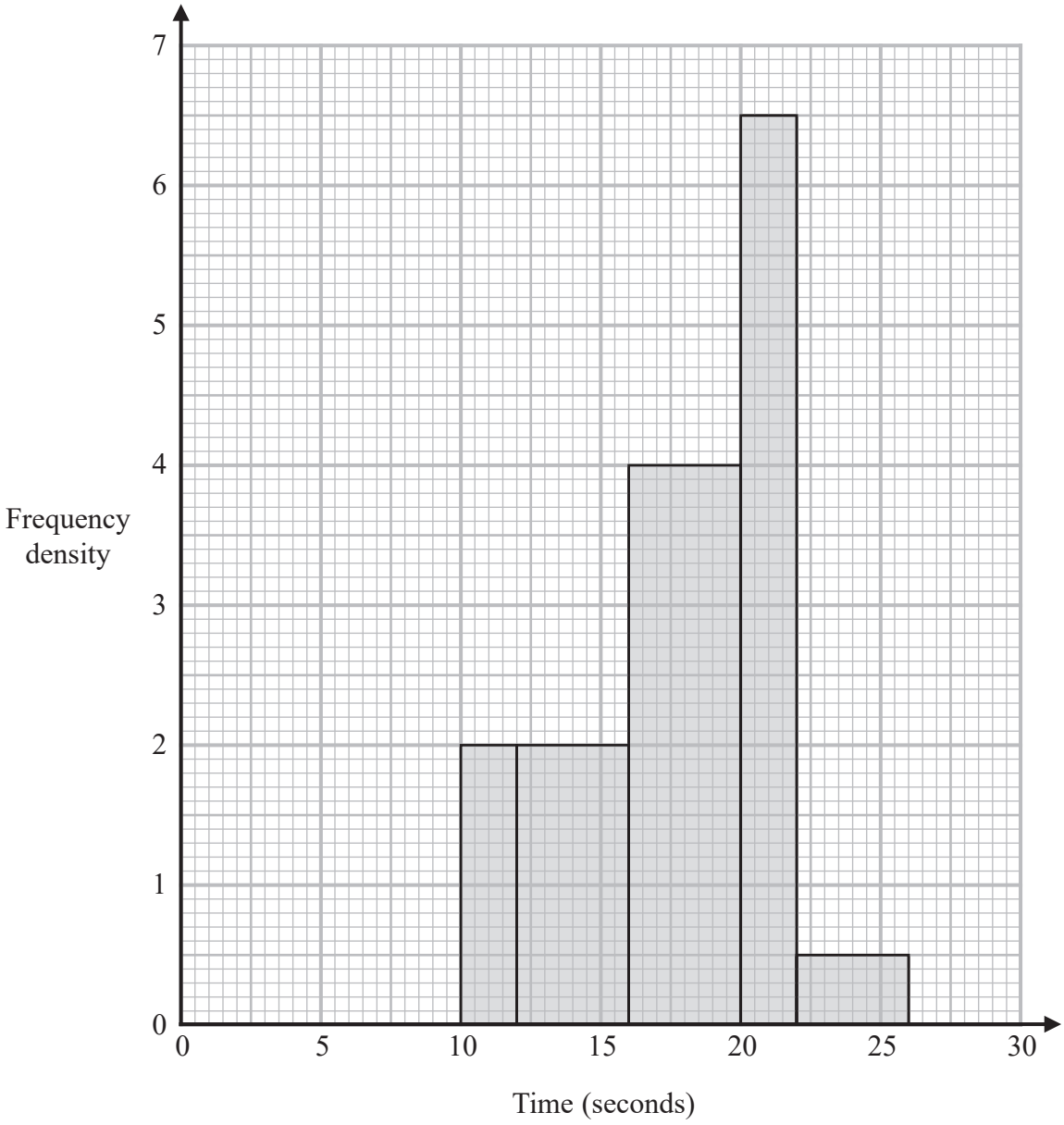

The histogram below gives information about the times taken by 43 students to run a different race.

(c) Work out an estimate for the median of the times taken by these 43 students to run the race.

..... seconds
(3)

(Total for Question 15 is 6 marks)

DO NOT WRITE IN THIS AREA
DO NOT WRITE IN THIS AREA
DO NOT WRITE IN THIS AREA

16

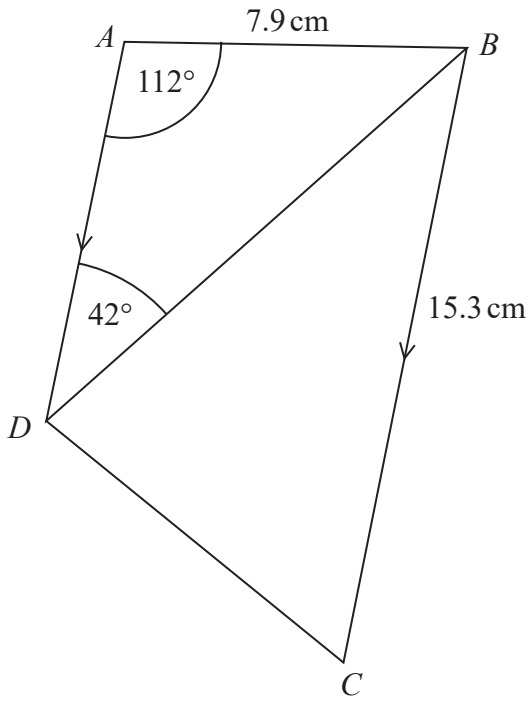

ABCD is a trapezium.

AD is parallel to *BC*.

Calculate the area of triangle *BCD*.
Give your answer correct to 1 decimal place.

..... cm^2

(Total for Question 16 is 4 marks)

DO NOT WRITE IN THIS AREA
DO NOT WRITE IN THIS AREA
DO NOT WRITE IN THIS AREA

17 (a) Show that the equation $x^3 + 2x - 6 = 0$ has a solution between $x = 1$ and $x = 2$

(2)

(b) Show that the equation $x^3 + 2x - 6 = 0$ can be rearranged to give $x = \dfrac{6}{x^2 + 2}$

(1)

(c) Starting with $x_0 = 1.45$

use the iteration formula $x_{n+1} = \dfrac{6}{x_n^{\,2} + 2}$ twice to find an estimate

for the solution of $x^3 + 2x - 6 = 0$

Give your answer correct to 4 decimal places.

.....

(3)

(Total for Question 17 is 6 marks)

DO NOT WRITE IN THIS AREA
DO NOT WRITE IN THIS AREA
DO NOT WRITE IN THIS AREA

18

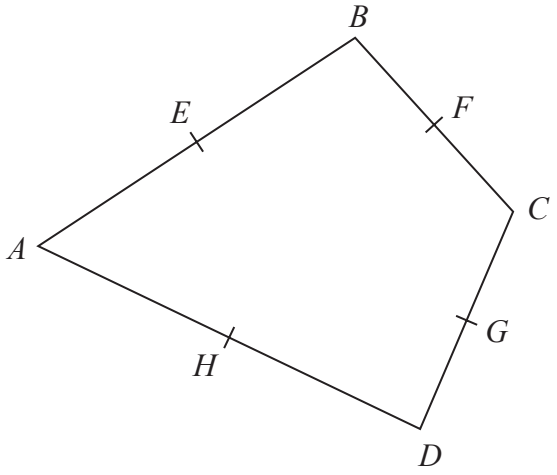

ABCD is a quadrilateral.

E, *F*, *G* and *H* are the midpoints of *AB*, *BC*, *CD* and *DA*.

$$\overrightarrow{AH} = \mathbf{a} \qquad \overrightarrow{AE} = \mathbf{b} \qquad \overrightarrow{DG} = \mathbf{c}$$

Prove, using vectors, that *EFGH* is a parallelogram.

(Total for Question 18 is 4 marks)

DO NOT WRITE IN THIS AREA
DO NOT WRITE IN THIS AREA
DO NOT WRITE IN THIS AREA

DO NOT WRITE IN THIS AREA
DO NOT WRITE IN THIS AREA
DO NOT WRITE IN THIS AREA

19 The functions f and g are such that

$$f(x) = (2x + 3)^2 \quad \text{and} \quad g(x) = 2x - 1$$

(a) Find $gf(-3)$

.....

(2)

(b) Find $g^{-1}(x)$

$g^{-1}(x) =$ .....

(2)

(Total for Question 19 is 4 marks)

20 Write

$$\frac{14}{3x-21}+\left[(x+4)\div\frac{2x^2-6x-56}{2x+3}\right] \text{ in the form } \frac{ax+b}{cx+d} \text{ where } a, b, c \text{ and } d \text{ are integers.}$$

.....

(Total for Question 20 is 4 marks)

DO NOT WRITE IN THIS AREA
DO NOT WRITE IN THIS AREA
DO NOT WRITE IN THIS AREA

21

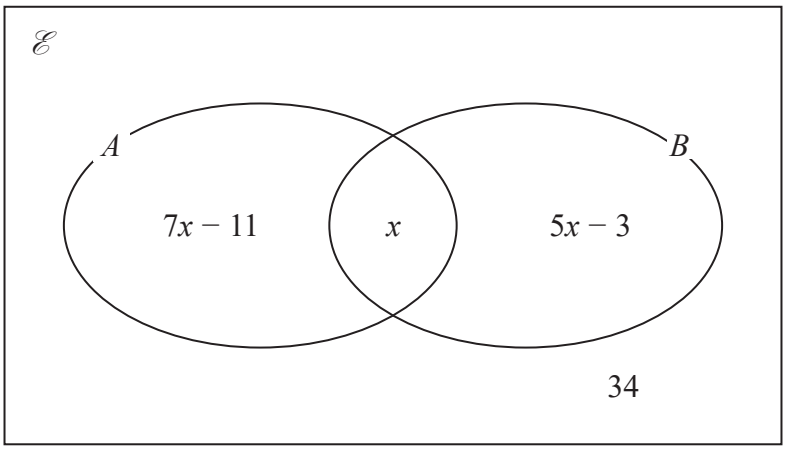

Vicky has a collection of medals.

The Venn diagram gives information about the number of medals in her collection where

$\mathscr{E}$ = {all medals}
A = {English medals}
B = {gold medals}

Vicky is going to take at random a medal from her collection.

Given that the medal is gold, the probability that the medal is English is $\frac{2}{11}$

Work out the number of medals in Vicky's collection.

.....

(Total for Question 21 is 4 marks)

TOTAL FOR PAPER IS 80 MARKS

P 6 9 5 3 4 A 0 1 9 2 0

DO NOT WRITE IN THIS AREA
DO NOT WRITE IN THIS AREA
DO NOT WRITE IN THIS AREA

BLANK PAGE

DO NOT WRITE IN THIS AREA
DO NOT WRITE IN THIS AREA
DO NOT WRITE IN THIS AREA